Naming Fractions Name:

Determine which letter best describes the shaded portion.

1)

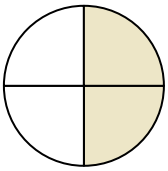

A. four quarters
B. two quarters
C. two halves

2)

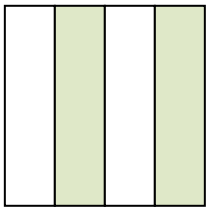

A. three quarters
B. two quarters
C. four quarters

3)

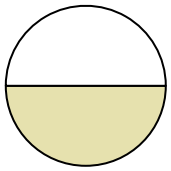

A. one half
B. two halves
C. four-fourths

4)

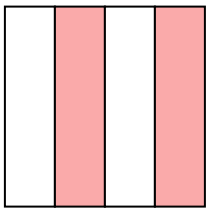

A. four-fourths
B. two-fourths
C. one quarter

5)

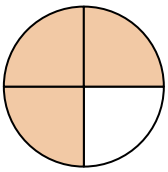

A. one half
B. two quarters
C. three-fourths

6)

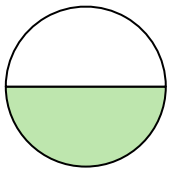

A. three-fourths
B. one half
C. four quarters

7)

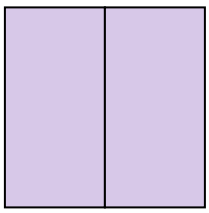

A. three-fourths
B. two halves
C. one half

8)

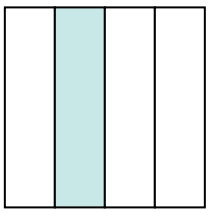

A. two quarters
B. three-fourths
C. one quarter

9)

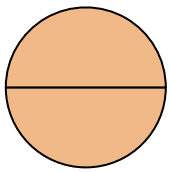

A. two halves
B. three quarters
C. one half

10)

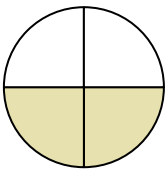

A. three quarters
B. one quarter
C. two-fourths

11)

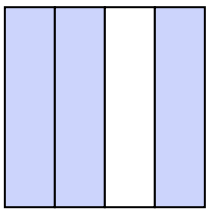

A. one half
B. four quarters
C. three-fourths

12)

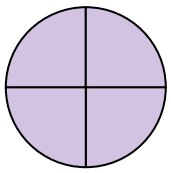

A. four quarters
B. one quarter
C. two quarters

Answers

1. _____
2. _____
3. _____
4. _____
5. _____
6. _____
7. _____
8. _____
9. _____
10. _____
11. _____
12. _____

1-10	92	83	75	67	58	50	42	33	25	17
11-12	8	0								

Naming Fractions

Name: **Answer Key**

Determine which letter best describes the shaded portion.

1)

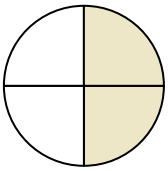

A. four quarters
B. two quarters
C. two halves

2)

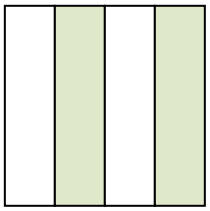

A. three quarters
B. two quarters
C. four quarters

3)

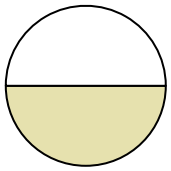

A. one half
B. two halves
C. four-fourths

4)

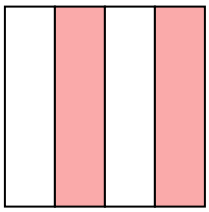

A. four-fourths
B. two-fourths
C. one quarter

5)

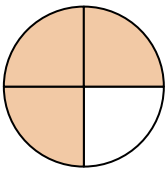

A. one half
B. two quarters
C. three-fourths

6)

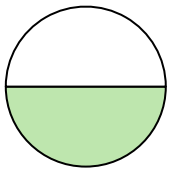

A. three-fourths
B. one half
C. four quarters

7)

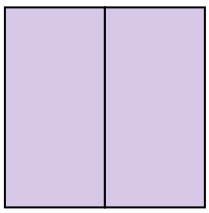

A. three-fourths
B. two halves
C. one half

8)

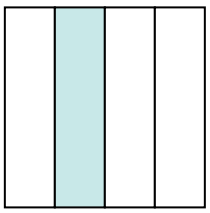

A. two quarters
B. three-fourths
C. one quarter

9)

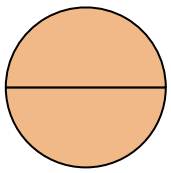

A. two halves
B. three quarters
C. one half

10)

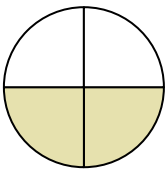

A. three quarters
B. one quarter
C. two-fourths

11)

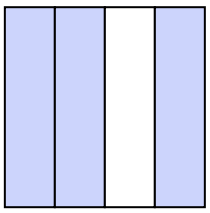

A. one half
B. four quarters
C. three-fourths

12)

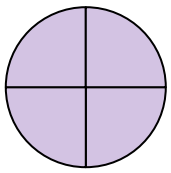

A. four quarters
B. one quarter
C. two quarters

Answers

1. B
2. B
3. A
4. B
5. C
6. B
7. B
8. C
9. A
10. C
11. C
12. A

1-10	92	83	75	67	58	50	42	33	25	17
11-12	8	0								

Naming Fractions Name:

Determine which letter best describes the shaded portion.

1)

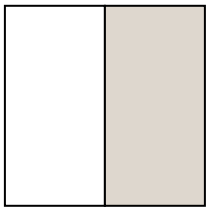

A. two halves
B. three-fourths
C. one half

2)

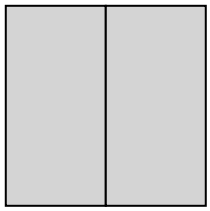

A. one half
B. three quarters
C. two halves

3)

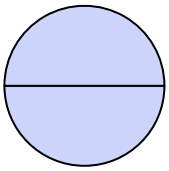

A. two halves
B. two-fourths
C. one-fourth

4)

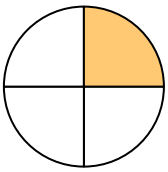

A. four-fourths
B. two quarters
C. one-fourth

5)

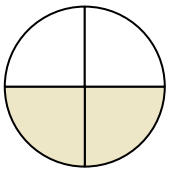

A. three quarters
B. one-fourth
C. two-fourths

6)

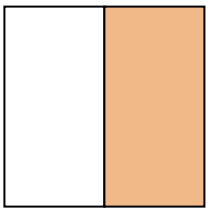

A. one quarter
B. two halves
C. one half

7)

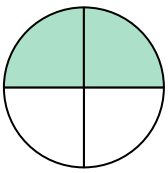

A. two quarters
B. three quarters
C. two halves

8)

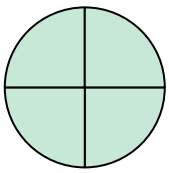

A. one quarter
B. two-fourths
C. four-fourths

9)

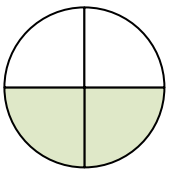

A. two halves
B. two-fourths
C. one quarter

10)

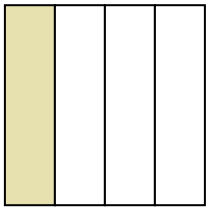

A. one quarter
B. two halves
C. four-fourths

11)

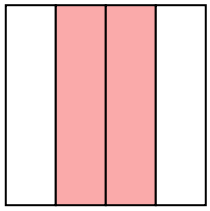

A. one-fourth
B. two quarters
C. four quarters

12)

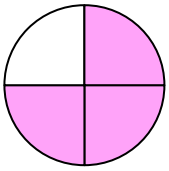

A. one-fourth
B. three-fourths
C. four quarters

Answers

1. _____
2. _____
3. _____
4. _____
5. _____
6. _____
7. _____
8. _____
9. _____
10. _____
11. _____
12. _____

1-10	92	83	75	67	58	50	42	33	25	17
11-12	8	0								

Naming Fractions

Name: **Answer Key**

Determine which letter best describes the shaded portion.

1)

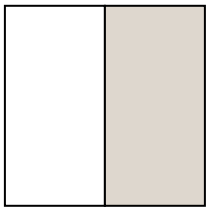

A. two halves
B. three-fourths
C. one half

2)

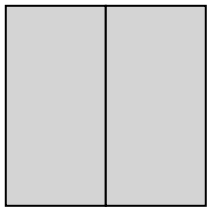

A. one half
B. three quarters
C. two halves

3)

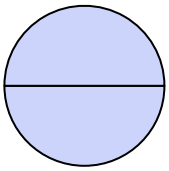

A. two halves
B. two-fourths
C. one-fourth

4)

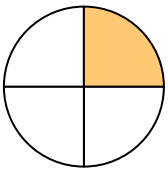

A. four-fourths
B. two quarters
C. one-fourth

5)

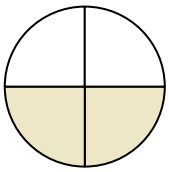

A. three quarters
B. one-fourth
C. two-fourths

6)

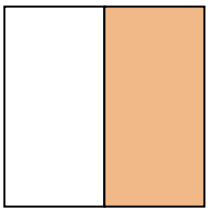

A. one quarter
B. two halves
C. one half

7)

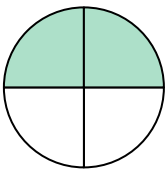

A. two quarters
B. three quarters
C. two halves

8)

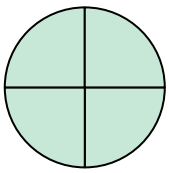

A. one quarter
B. two-fourths
C. four-fourths

9)

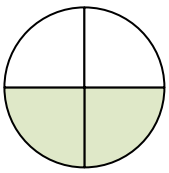

A. two halves
B. two-fourths
C. one quarter

10)

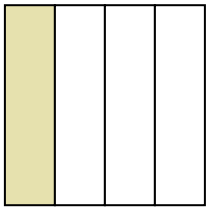

A. one quarter
B. two halves
C. four-fourths

11)

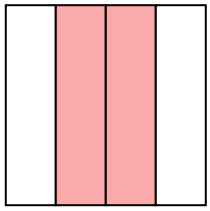

A. one-fourth
B. two quarters
C. four quarters

12)

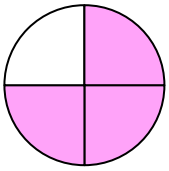

A. one-fourth
B. three-fourths
C. four quarters

Answers

1. C
2. C
3. A
4. C
5. C
6. C
7. A
8. C
9. B
10. A
11. B
12. B

1-10	92	83	75	67	58	50	42	33	25	17
11-12	8	0								

Naming Fractions Name:

Determine which letter best describes the shaded portion.

1)

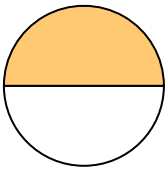

A. one-fourth
B. four quarters
C. one half

2)

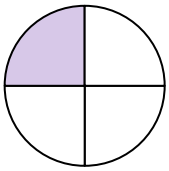

A. one quarter
B. two quarters
C. one half

3)

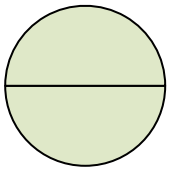

A. one-fourth
B. two halves
C. three quarters

4)

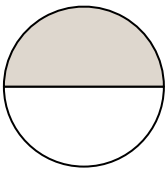

A. four quarters
B. two halves
C. one half

5)

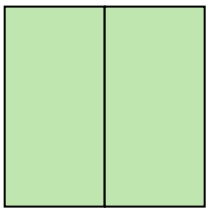

A. two halves
B. one half
C. two-fourths

6)

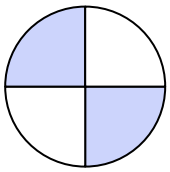

A. two-fourths
B. three-fourths
C. four quarters

7)

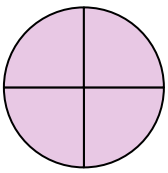

A. one-fourth
B. three quarters
C. four-fourths

8)

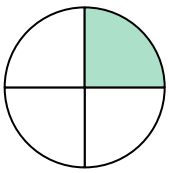

A. three quarters
B. two quarters
C. one quarter

9)

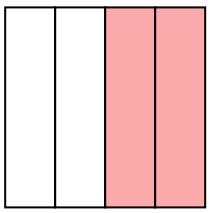

A. one quarter
B. two halves
C. two quarters

10)

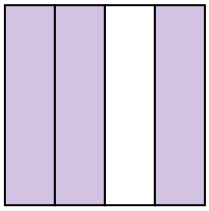

A. two halves
B. three quarters
C. four-fourths

11)

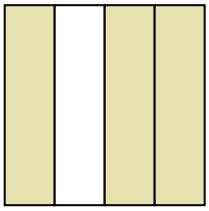

A. one quarter
B. three-fourths
C. two-fourths

12)

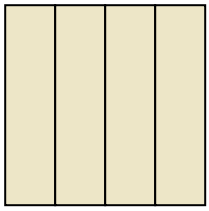

A. two-fourths
B. four quarters
C. one half

Answers

1. _____
2. _____
3. _____
4. _____
5. _____
6. _____
7. _____
8. _____
9. _____
10. _____
11. _____
12. _____

1-10	92	83	75	67	58	50	42	33	25	17
11-12	8	0								

Naming Fractions

Name: **Answer Key**

Determine which letter best describes the shaded portion.

1)

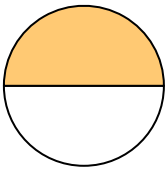

A. one-fourth
B. four quarters
C. one half

2)

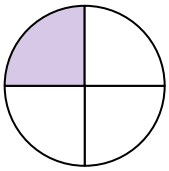

A. one quarter
B. two quarters
C. one half

3)

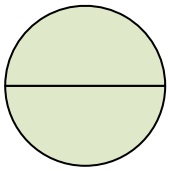

A. one-fourth
B. two halves
C. three quarters

4)

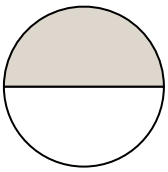

A. four quarters
B. two halves
C. one half

5)

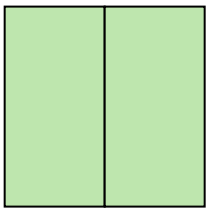

A. two halves
B. one half
C. two-fourths

6)

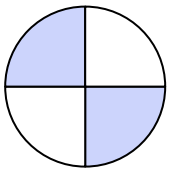

A. two-fourths
B. three-fourths
C. four quarters

7)

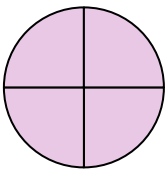

A. one-fourth
B. three quarters
C. four-fourths

8)

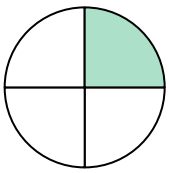

A. three quarters
B. two quarters
C. one quarter

9)

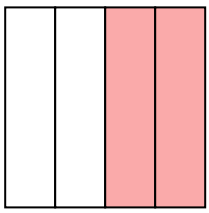

A. one quarter
B. two halves
C. two quarters

10)

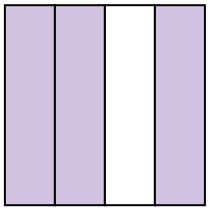

A. two halves
B. three quarters
C. four-fourths

11)

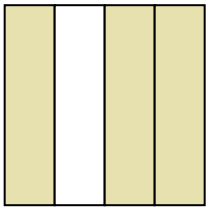

A. one quarter
B. three-fourths
C. two-fourths

12)

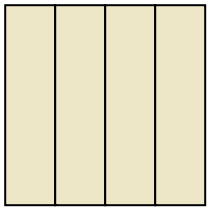

A. two-fourths
B. four quarters
C. one half

Answers

1. C
2. A
3. B
4. C
5. A
6. A
7. C
8. C
9. C
10. B
11. B
12. B

1-10	92	83	75	67	58	50	42	33	25	17
11-12	8	0								

Naming Fractions Name:

Determine which letter best describes the shaded portion.

1)

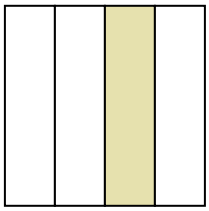

A. two-fourths
B. one quarter
C. four quarters

2)

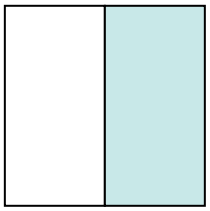

A. one half
B. three-fourths
C. two halves

3)

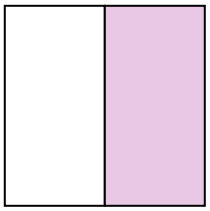

A. one half
B. two halves
C. three quarters

4)

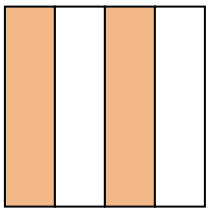

A. two quarters
B. four quarters
C. two halves

5)

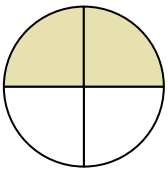

A. four quarters
B. two quarters
C. three quarters

6)

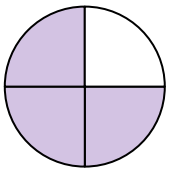

A. two quarters
B. one half
C. three quarters

7)

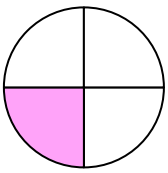

A. two quarters
B. two halves
C. one-fourth

8)

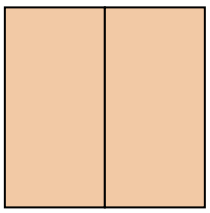

A. two halves
B. two quarters
C. three-fourths

9)

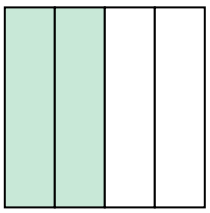

A. four quarters
B. two-fourths
C. one quarter

10)

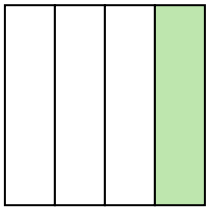

A. three quarters
B. one half
C. one quarter

11)

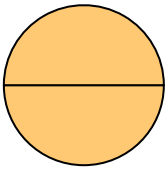

A. three quarters
B. one half
C. two halves

12)

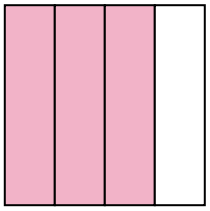

A. three-fourths
B. four-fourths
C. one-fourth

Answers

1. _____
2. _____
3. _____
4. _____
5. _____
6. _____
7. _____
8. _____
9. _____
10. _____
11. _____
12. _____

1-10	92	83	75	67	58	50	42	33	25	17
11-12	8	0								

Determine which letter best describes the shaded portion.

1)

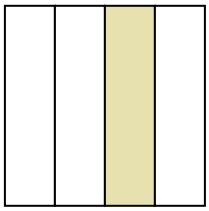

A. two-fourths
B. one quarter
C. four quarters

2)

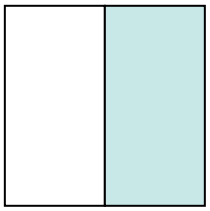

A. one half
B. three-fourths
C. two halves

3)

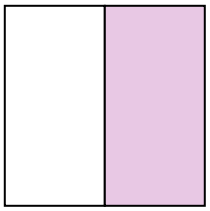

A. one half
B. two halves
C. three quarters

4)

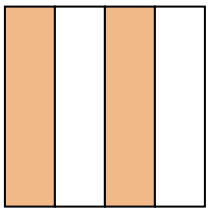

A. two quarters
B. four quarters
C. two halves

5)

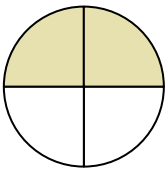

A. four quarters
B. two quarters
C. three quarters

6)

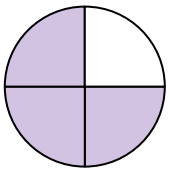

A. two quarters
B. one half
C. three quarters

7)

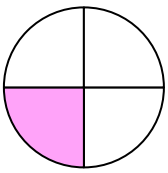

A. two quarters
B. two halves
C. one-fourth

8)

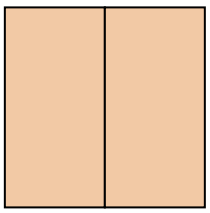

A. two halves
B. two quarters
C. three-fourths

9)

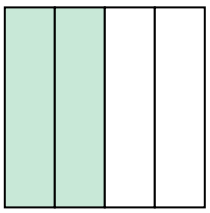

A. four quarters
B. two-fourths
C. one quarter

10)

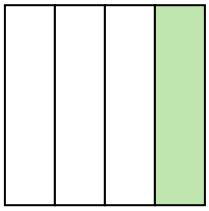

A. three quarters
B. one half
C. one quarter

11)

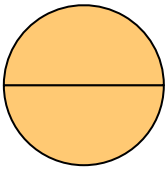

A. three quarters
B. one half
C. two halves

12)

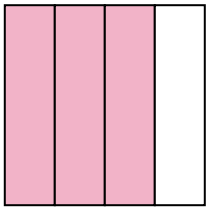

A. three-fourths
B. four-fourths
C. one-fourth

Answers

1. B
2. A
3. A
4. A
5. B
6. C
7. C
8. A
9. B
10. C
11. C
12. A

1-10	92	83	75	67	58	50	42	33	25	17
11-12	8	0								

Naming Fractions Name:

Determine which letter best describes the shaded portion.

1)

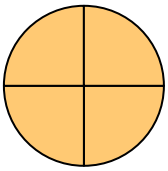

A. one-fourth
B. three-fourths
C. four-fourths

2)

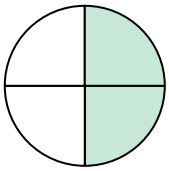

A. one-fourth
B. four quarters
C. two quarters

3)

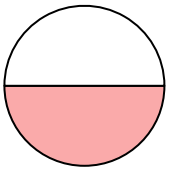

A. three-fourths
B. four-fourths
C. one half

4)

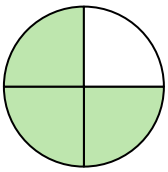

A. one half
B. two halves
C. three quarters

5)

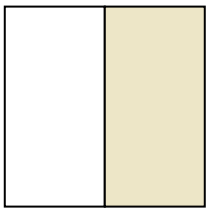

A. three quarters
B. two halves
C. one half

6)

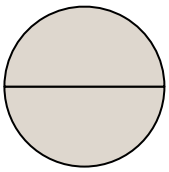

A. one half
B. two halves
C. one-fourth

7)

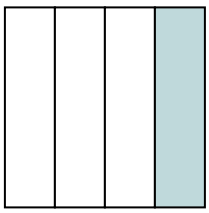

A. two quarters
B. one-fourth
C. four-fourths

8)

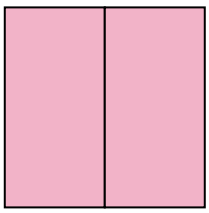

A. two halves
B. one half
C. one-fourth

9)

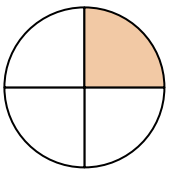

A. one-fourth
B. three-fourths
C. four-fourths

10)

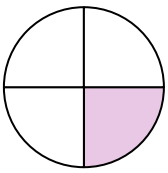

A. one quarter
B. one half
C. four-fourths

11)

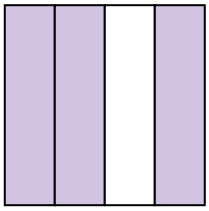

A. four quarters
B. three-fourths
C. two halves

12)

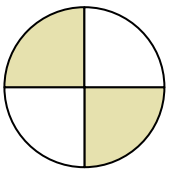

A. four-fourths
B. two-fourths
C. two halves

Answers

1. _____
2. _____
3. _____
4. _____
5. _____
6. _____
7. _____
8. _____
9. _____
10. _____
11. _____
12. _____

1-10	92	83	75	67	58	50	42	33	25	17
11-12	8	0								

Naming Fractions

Name: **Answer Key**

Determine which letter best describes the shaded portion.

1)

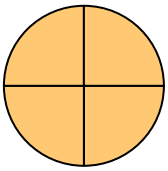

A. one-fourth
B. three-fourths
C. four-fourths

2)

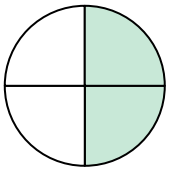

A. one-fourth
B. four quarters
C. two quarters

3)

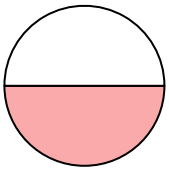

A. three-fourths
B. four-fourths
C. one half

4)

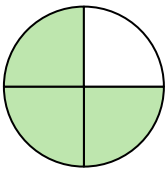

A. one half
B. two halves
C. three quarters

5)

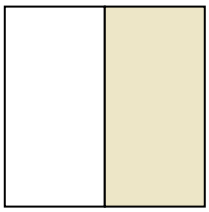

A. three quarters
B. two halves
C. one half

6)

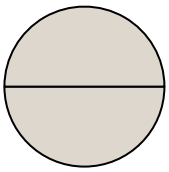

A. one half
B. two halves
C. one-fourth

7)

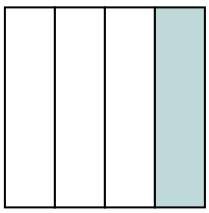

A. two quarters
B. one-fourth
C. four-fourths

8)

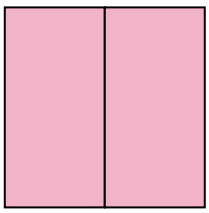

A. two halves
B. one half
C. one-fourth

9)

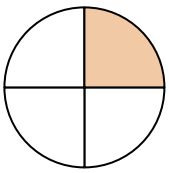

A. one-fourth
B. three-fourths
C. four-fourths

10)

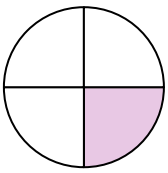

A. one quarter
B. one half
C. four-fourths

11)

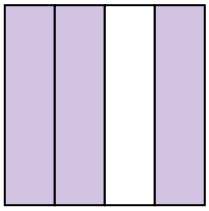

A. four quarters
B. three-fourths
C. two halves

12)

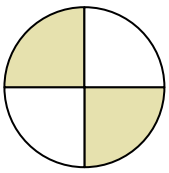

A. four-fourths
B. two-fourths
C. two halves

Answers

1. C
2. C
3. C
4. C
5. C
6. B
7. B
8. A
9. A
10. A
11. B
12. B

1-10	92	83	75	67	58	50	42	33	25	17
11-12	8	0								

Naming Fractions Name:

Determine which letter best describes the shaded portion.

1)

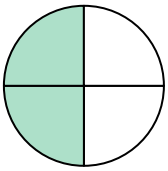

A. three quarters
B. two-fourths
C. two halves

2)

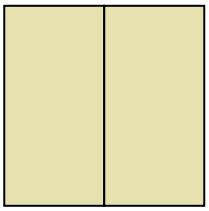

A. two-fourths
B. one half
C. two halves

3)

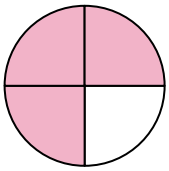

A. four quarters
B. two halves
C. three quarters

4)

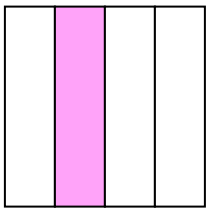

A. one-fourth
B. one half
C. four quarters

5)

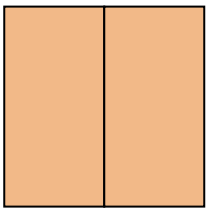

A. two quarters
B. one-fourth
C. two halves

6)

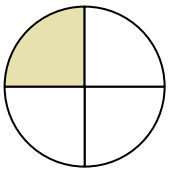

A. one quarter
B. two halves
C. one half

7)

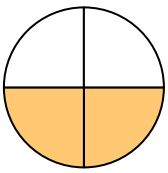

A. one quarter
B. two halves
C. two-fourths

8)

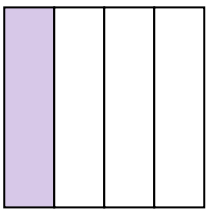

A. two quarters
B. two halves
C. one-fourth

9)

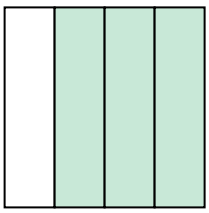

A. three quarters
B. two halves
C. one quarter

10)

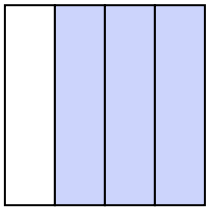

A. one quarter
B. three-fourths
C. one half

11)

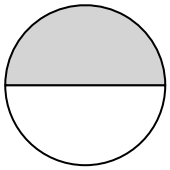

A. three quarters
B. one half
C. one quarter

12)

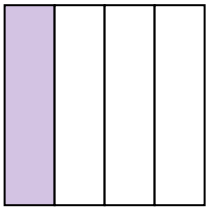

A. two halves
B. four quarters
C. one quarter

Answers

1. _____
2. _____
3. _____
4. _____
5. _____
6. _____
7. _____
8. _____
9. _____
10. _____
11. _____
12. _____

1-10	92	83	75	67	58	50	42	33	25	17
11-12	8	0								

Naming Fractions

Name: **Answer Key**

Determine which letter best describes the shaded portion.

1)

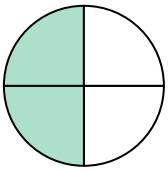

A. three quarters
B. two-fourths
C. two halves

2)

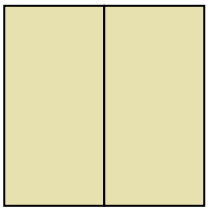

A. two-fourths
B. one half
C. two halves

3)

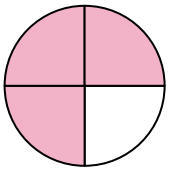

A. four quarters
B. two halves
C. three quarters

4)

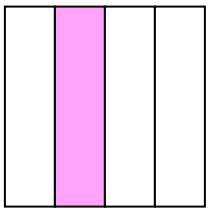

A. one-fourth
B. one half
C. four quarters

5)

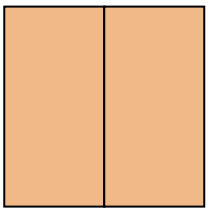

A. two quarters
B. one-fourth
C. two halves

6)

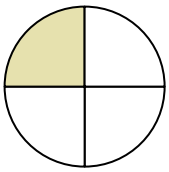

A. one quarter
B. two halves
C. one half

7)

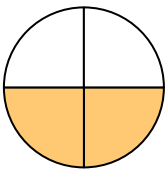

A. one quarter
B. two halves
C. two-fourths

8)

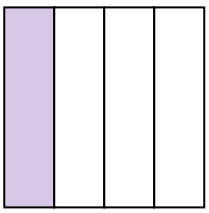

A. two quarters
B. two halves
C. one-fourth

9)

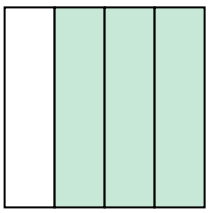

A. three quarters
B. two halves
C. one quarter

10)

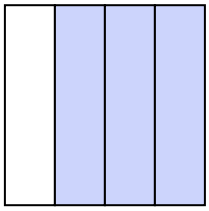

A. one quarter
B. three-fourths
C. one half

11)

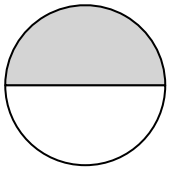

A. three quarters
B. one half
C. one quarter

12)

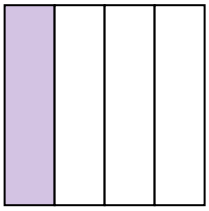

A. two halves
B. four quarters
C. one quarter

Answers

1. B
2. C
3. C
4. A
5. C
6. A
7. C
8. C
9. A
10. B
11. B
12. C

1-10	92	83	75	67	58	50	42	33	25	17
11-12	8	0								

Naming Fractions Name:

Determine which letter best describes the shaded portion.

1)

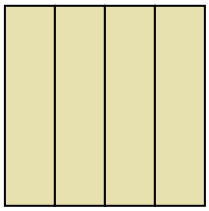

A. three-fourths
B. four quarters
C. one half

2)

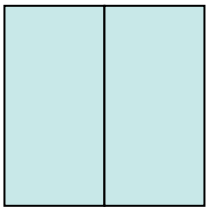

A. two-fourths
B. three quarters
C. two halves

3)

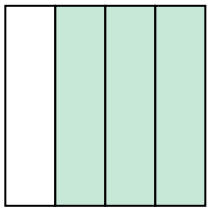

A. two-fourths
B. one half
C. three-fourths

4)

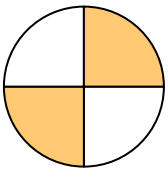

A. two halves
B. two quarters
C. four quarters

5)

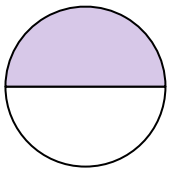

A. one half
B. one-fourth
C. three quarters

6)

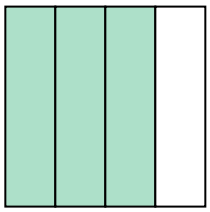

A. one quarter
B. three quarters
C. two halves

7)

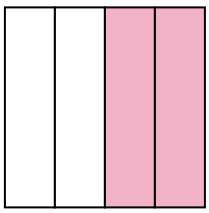

A. two halves
B. one-fourth
C. two-fourths

8)

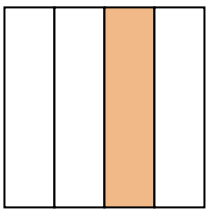

A. two quarters
B. one half
C. one-fourth

9)

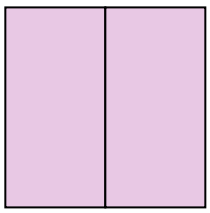

A. three quarters
B. two halves
C. two quarters

10)

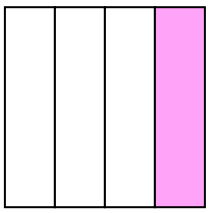

A. two quarters
B. one half
C. one-fourth

11)

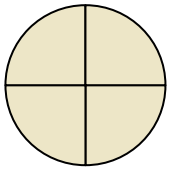

A. three-fourths
B. one half
C. four-fourths

12)

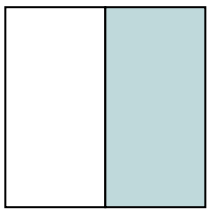

A. three-fourths
B. one half
C. one quarter

Answers

1. _____
2. _____
3. _____
4. _____
5. _____
6. _____
7. _____
8. _____
9. _____
10. _____
11. _____
12. _____

1-10	92	83	75	67	58	50	42	33	25	17
11-12	8	0								

Naming Fractions Name: **Answer Key**

Determine which letter best describes the shaded portion.

1)

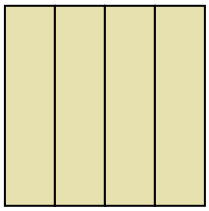

A. three-fourths
B. four quarters
C. one half

2)

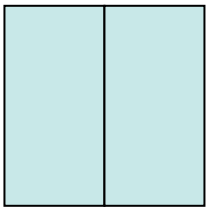

A. two-fourths
B. three quarters
C. two halves

3)

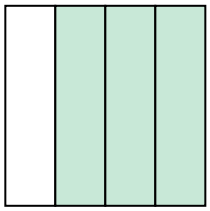

A. two-fourths
B. one half
C. three-fourths

4)

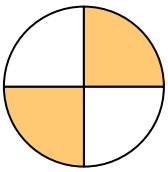

A. two halves
B. two quarters
C. four quarters

5)

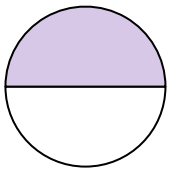

A. one half
B. one-fourth
C. three quarters

6)

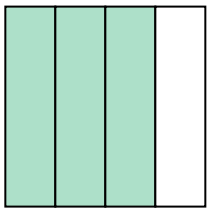

A. one quarter
B. three quarters
C. two halves

7)

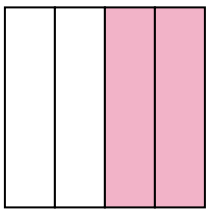

A. two halves
B. one-fourth
C. two-fourths

8)

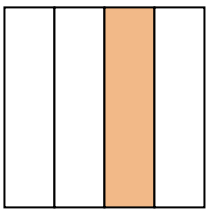

A. two quarters
B. one half
C. one-fourth

9)

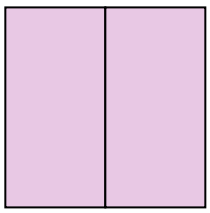

A. three quarters
B. two halves
C. two quarters

10)

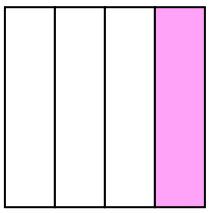

A. two quarters
B. one half
C. one-fourth

11)

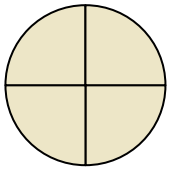

A. three-fourths
B. one half
C. four-fourths

12)

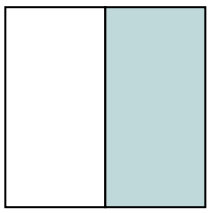

A. three-fourths
B. one half
C. one quarter

Answers

1. B
2. C
3. C
4. B
5. A
6. B
7. C
8. C
9. B
10. C
11. C
12. B

1-10	92	83	75	67	58	50	42	33	25	17
11-12	8	0								

Naming Fractions Name:

Determine which letter best describes the shaded portion.

1)

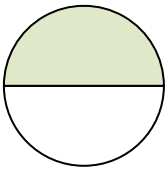

A. four-fourths
B. one half
C. two halves

2)

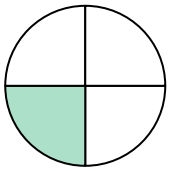

A. one quarter
B. four-fourths
C. one half

3)

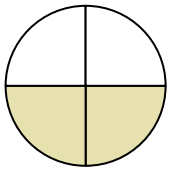

A. two-fourths
B. three-fourths
C. one-fourth

4)

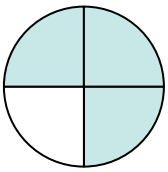

A. two halves
B. three-fourths
C. one quarter

5)

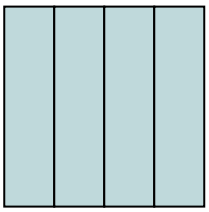

A. three-fourths
B. one half
C. four-fourths

6)

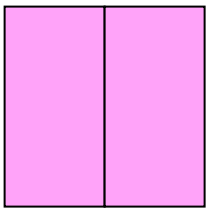

A. one half
B. two halves
C. three-fourths

7)

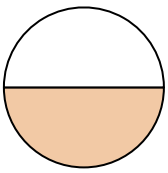

A. four-fourths
B. three-fourths
C. one half

8)

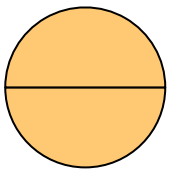

A. two halves
B. one quarter
C. two quarters

9)

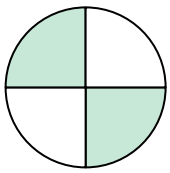

A. two quarters
B. two halves
C. one-fourth

10)

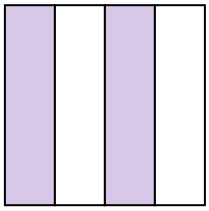

A. three-fourths
B. one quarter
C. two quarters

11)

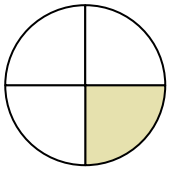

A. one half
B. four-fourths
C. one-fourth

12)

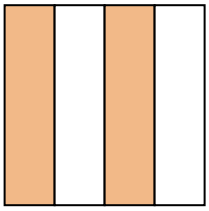

A. one-fourth
B. two-fourths
C. four-fourths

Answers

1. _____
2. _____
3. _____
4. _____
5. _____
6. _____
7. _____
8. _____
9. _____
10. _____
11. _____
12. _____

1-10	92	83	75	67	58	50	42	33	25	17
11-12	8	0								

Determine which letter best describes the shaded portion.

1)

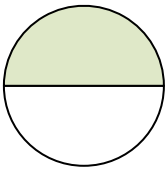

A. four-fourths
B. one half
C. two halves

2)

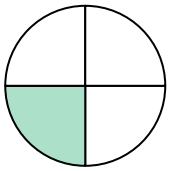

A. one quarter
B. four-fourths
C. one half

3)

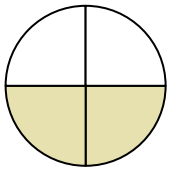

A. two-fourths
B. three-fourths
C. one-fourth

4)

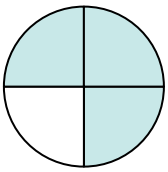

A. two halves
B. three-fourths
C. one quarter

5)

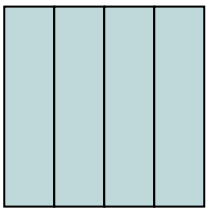

A. three-fourths
B. one half
C. four-fourths

6)

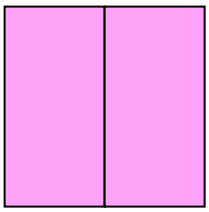

A. one half
B. two halves
C. three-fourths

7)

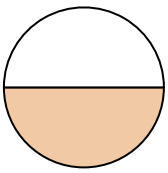

A. four-fourths
B. three-fourths
C. one half

8)

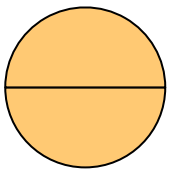

A. two halves
B. one quarter
C. two quarters

9)

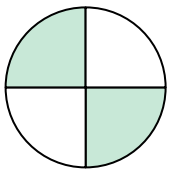

A. two quarters
B. two halves
C. one-fourth

10)

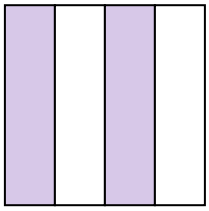

A. three-fourths
B. one quarter
C. two quarters

11)

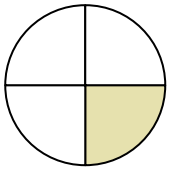

A. one half
B. four-fourths
C. one-fourth

12)

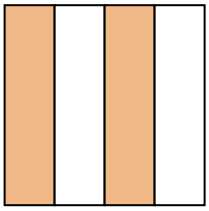

A. one-fourth
B. two-fourths
C. four-fourths

Answers

1. B
2. A
3. A
4. B
5. C
6. B
7. C
8. A
9. A
10. C
11. C
12. B

1-10	92	83	75	67	58	50	42	33	25	17
11-12	8	0								

Determine which letter best describes the shaded portion.

1)

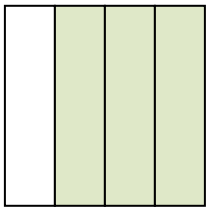

A. three-fourths
B. one quarter
C. two halves

2)

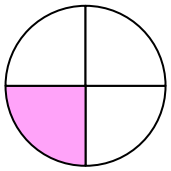

A. one quarter
B. two halves
C. two quarters

3)

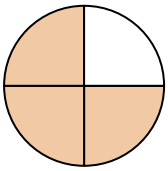

A. one quarter
B. three quarters
C. two halves

4)

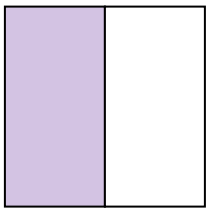

A. one quarter
B. two halves
C. one half

5)

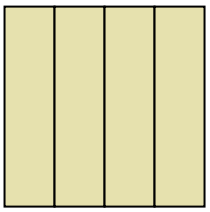

A. four-fourths
B. one half
C. two quarters

6)

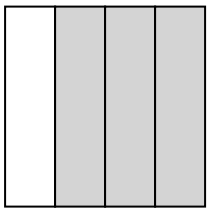

A. three-fourths
B. one quarter
C. two-fourths

7)

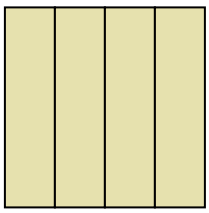

A. three quarters
B. four-fourths
C. one half

8)

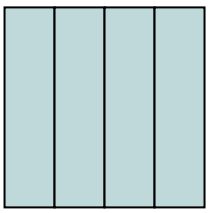

A. four quarters
B. one quarter
C. two quarters

9)

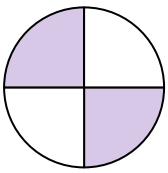

A. two halves
B. two-fourths
C. four quarters

10)

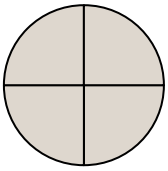

A. one half
B. one-fourth
C. four quarters

11)

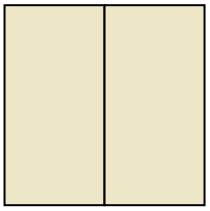

A. two halves
B. one quarter
C. three-fourths

12)

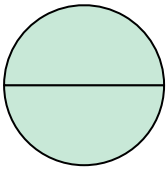

A. two halves
B. one quarter
C. three-fourths

Answers

1. _____
2. _____
3. _____
4. _____
5. _____
6. _____
7. _____
8. _____
9. _____
10. _____
11. _____
12. _____

1-10	92	83	75	67	58	50	42	33	25	17
11-12	8	0								

Naming Fractions

Name: **Answer Key**

Determine which letter best describes the shaded portion.

1)

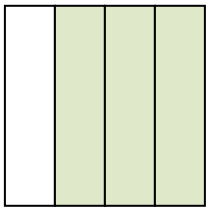

A. three-fourths
B. one quarter
C. two halves

2)

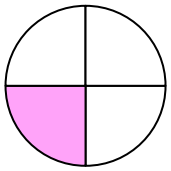

A. one quarter
B. two halves
C. two quarters

3)

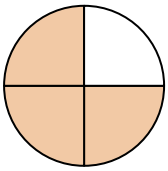

A. one quarter
B. three quarters
C. two halves

4)

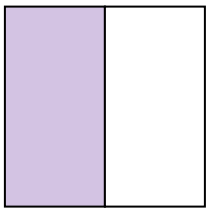

A. one quarter
B. two halves
C. one half

5)

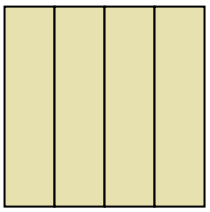

A. four-fourths
B. one half
C. two quarters

6)

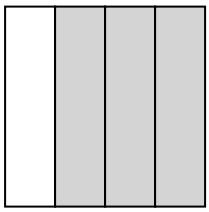

A. three-fourths
B. one quarter
C. two-fourths

7)

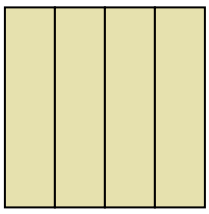

A. three quarters
B. four-fourths
C. one half

8)

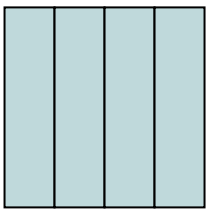

A. four quarters
B. one quarter
C. two quarters

9)

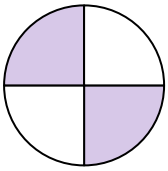

A. two halves
B. two-fourths
C. four quarters

10)

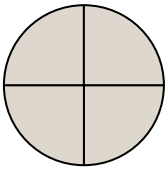

A. one half
B. one-fourth
C. four quarters

11)

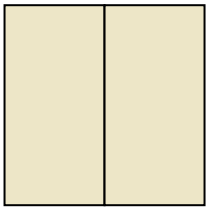

A. two halves
B. one quarter
C. three-fourths

12)

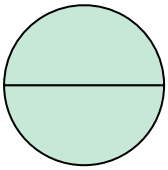

A. two halves
B. one quarter
C. three-fourths

Answers

1. A
2. A
3. B
4. C
5. A
6. A
7. B
8. A
9. B
10. C
11. A
12. A

1-10	92	83	75	67	58	50	42	33	25	17
11-12	8	0								

Naming Fractions Name:

Determine which letter best describes the shaded portion.

1)

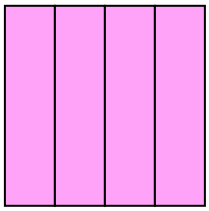

A. four-fourths
B. one half
C. three quarters

2)

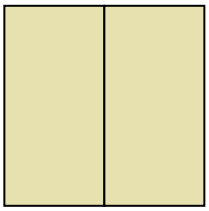

A. one-fourth
B. two halves
C. two quarters

3)

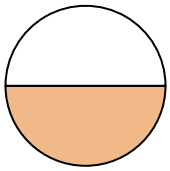

A. two halves
B. one half
C. three-fourths

4)

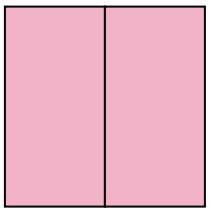

A. two halves
B. three-fourths
C. two-fourths

5)

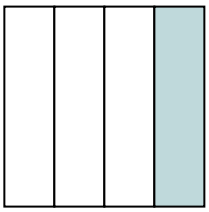

A. one quarter
B. two quarters
C. one half

6)

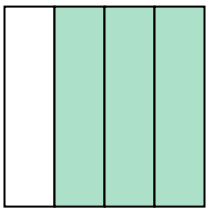

A. one-fourth
B. three quarters
C. two halves

7)

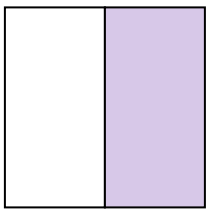

A. four quarters
B. one half
C. two halves

8)

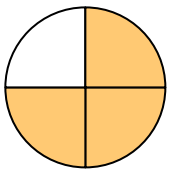

A. three-fourths
B. four-fourths
C. two-fourths

9)

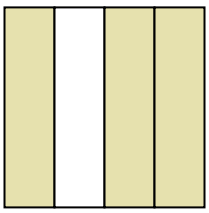

A. four-fourths
B. one-fourth
C. three-fourths

10)

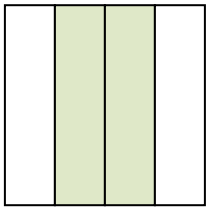

A. two-fourths
B. two halves
C. four-fourths

11)

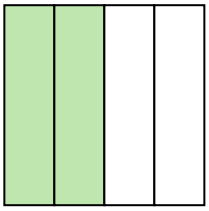

A. two halves
B. two-fourths
C. one-fourth

12)

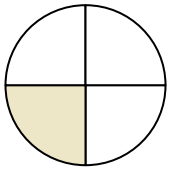

A. two halves
B. four-fourths
C. one-fourth

Answers

1. _____
2. _____
3. _____
4. _____
5. _____
6. _____
7. _____
8. _____
9. _____
10. _____
11. _____
12. _____

1-10	92	83	75	67	58	50	42	33	25	17
11-12	8	0								

Naming Fractions

Name: **Answer Key**

Determine which letter best describes the shaded portion.

1)

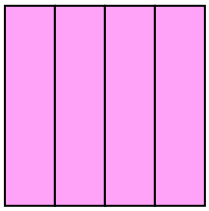

A. four-fourths
B. one half
C. three quarters

2)

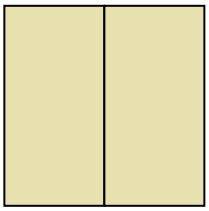

A. one-fourth
B. two halves
C. two quarters

3)

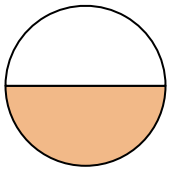

A. two halves
B. one half
C. three-fourths

4)

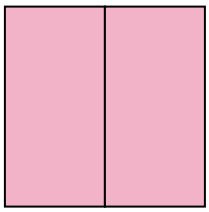

A. two halves
B. three-fourths
C. two-fourths

5)

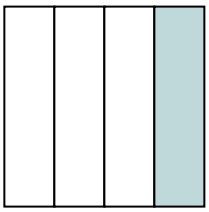

A. one quarter
B. two quarters
C. one half

6)

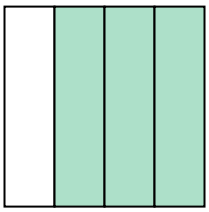

A. one-fourth
B. three quarters
C. two halves

7)

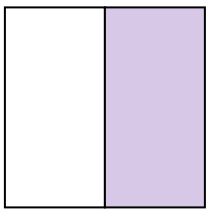

A. four quarters
B. one half
C. two halves

8)

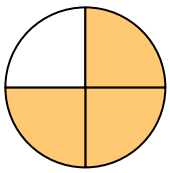

A. three-fourths
B. four-fourths
C. two-fourths

9)

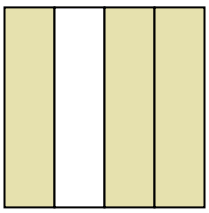

A. four-fourths
B. one-fourth
C. three-fourths

10)

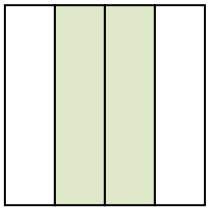

A. two-fourths
B. two halves
C. four-fourths

11)

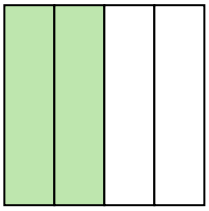

A. two halves
B. two-fourths
C. one-fourth

12)

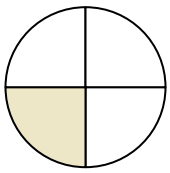

A. two halves
B. four-fourths
C. one-fourth

Answers

1. A
2. B
3. B
4. A
5. A
6. B
7. B
8. A
9. C
10. A
11. B
12. C

1-10	92	83	75	67	58	50	42	33	25	17
11-12	8	0								